Nome: _____ **Data:** ____/____/_____

1.

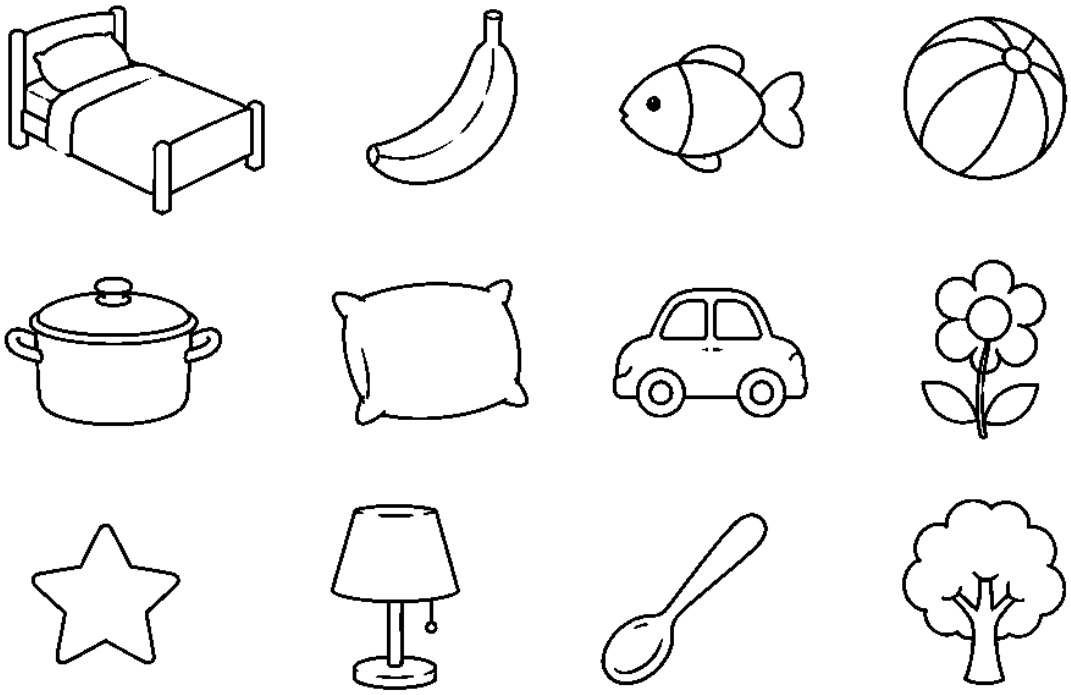

CIRCULE OS OBJETOS ENCONTRADOS NO QUARTO.

2. O QUE É MAIS LARGO? CIRCULE.

1

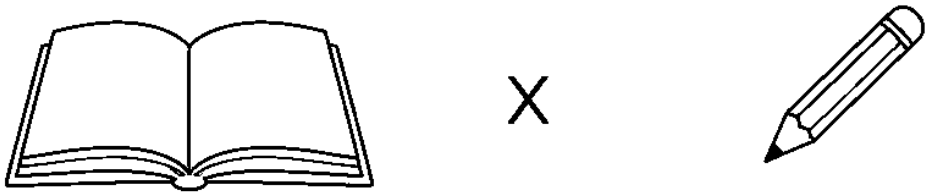

2

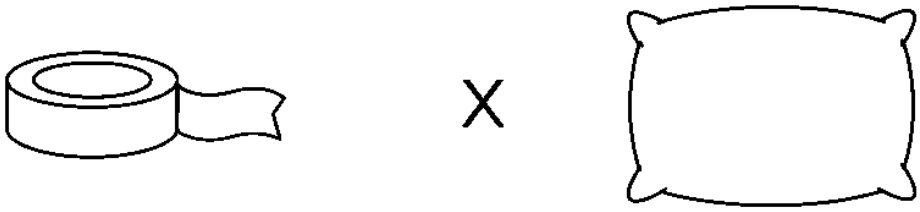

3

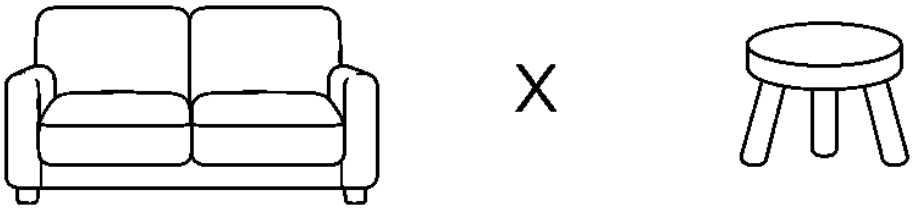

Nome: _____ **Data:** ____/____/_____

1.

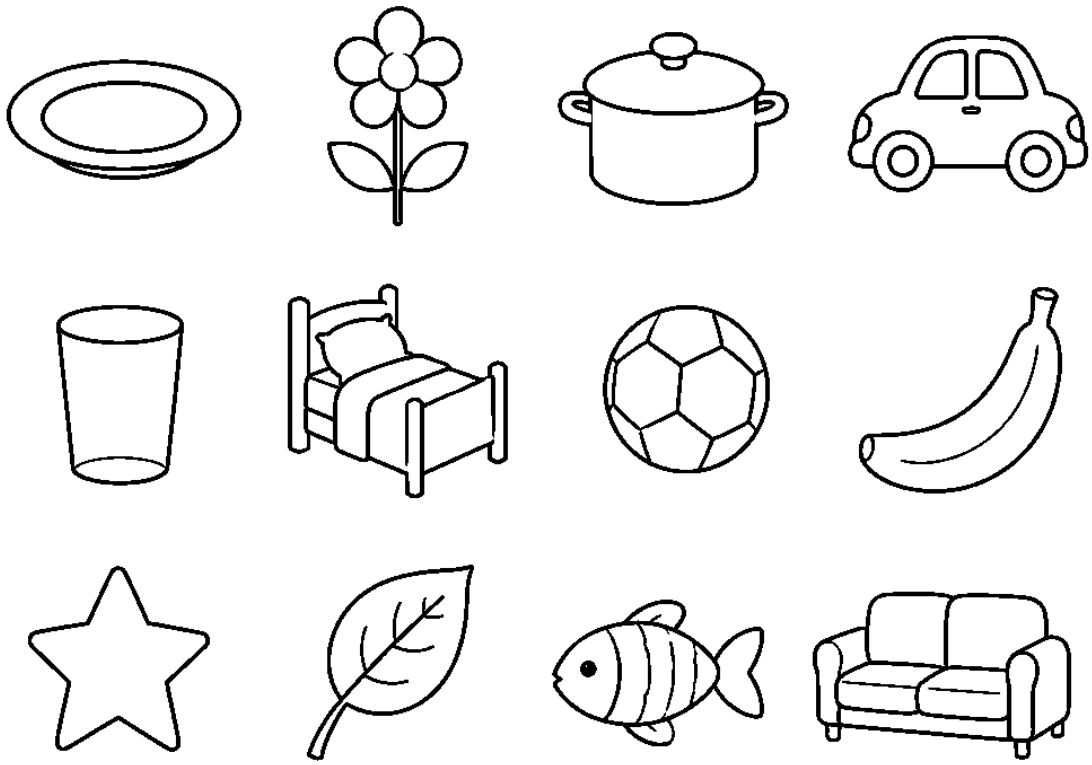

CIRCULE OS OBJETOS QUE USAMOS NA COZINHA.

2. O QUE É PONTUDO? CIRCULE.

CONJUNTO 1

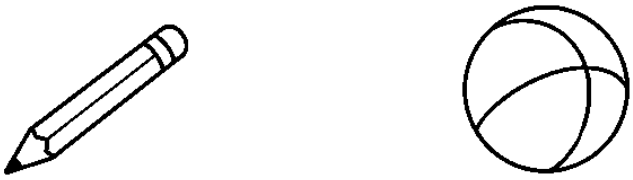

CONJUNTO 2

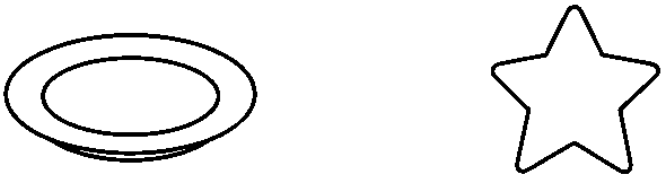

CONJUNTO 3

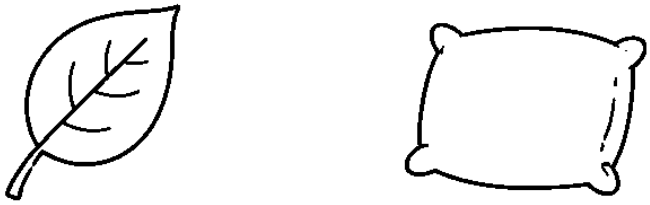

Nome: _____ **Data:** ____/____/_____

1.

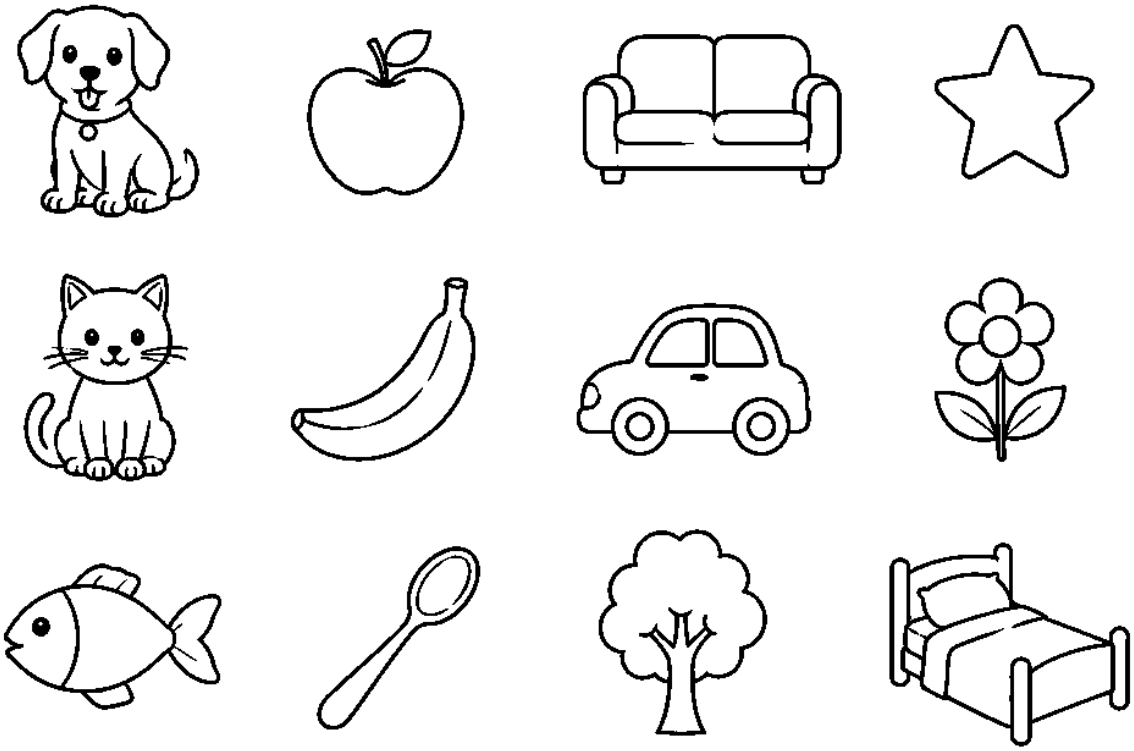

CIRCULE OS ANIMAIS.

2. O QUE É MAIS LEVE? CIRCULE.

1 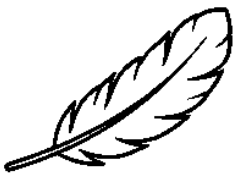 X 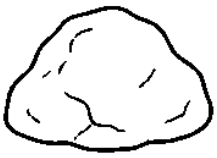

2 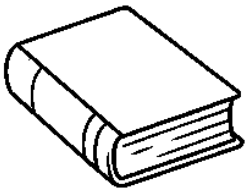 X 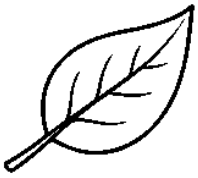

3 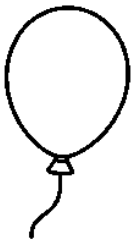 X 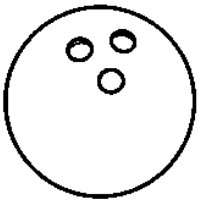

Nome: _____ **Data:** ____/____/_____

1.

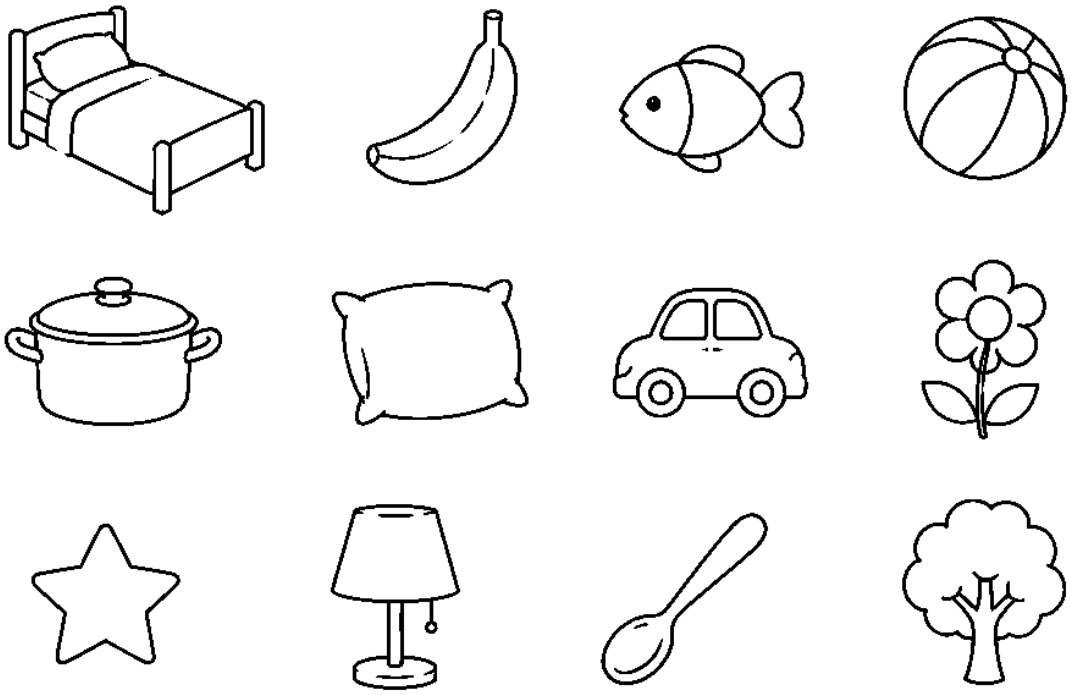

CIRCULE OS OBJETOS ENCONTRADOS NO QUARTO.

2. O QUE É MAIS LARGO? CIRCULE.

1

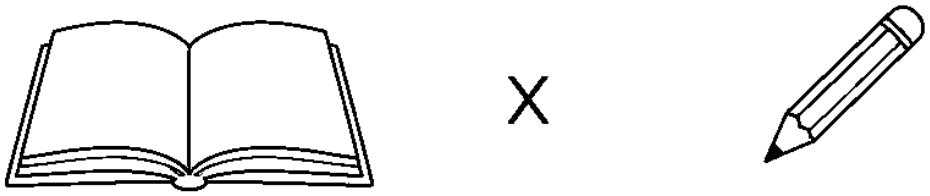

2

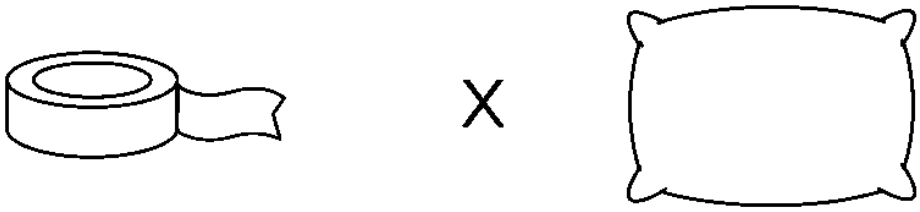

3

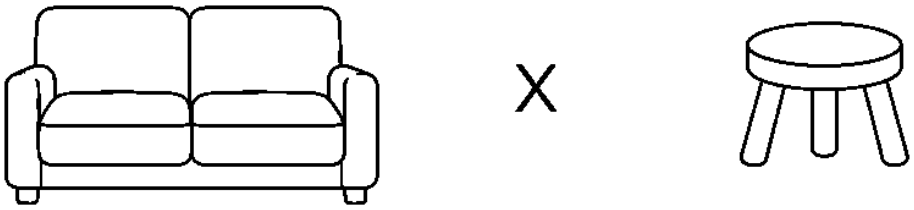

Nome: _____ **Data:** ____/____/_____

1.

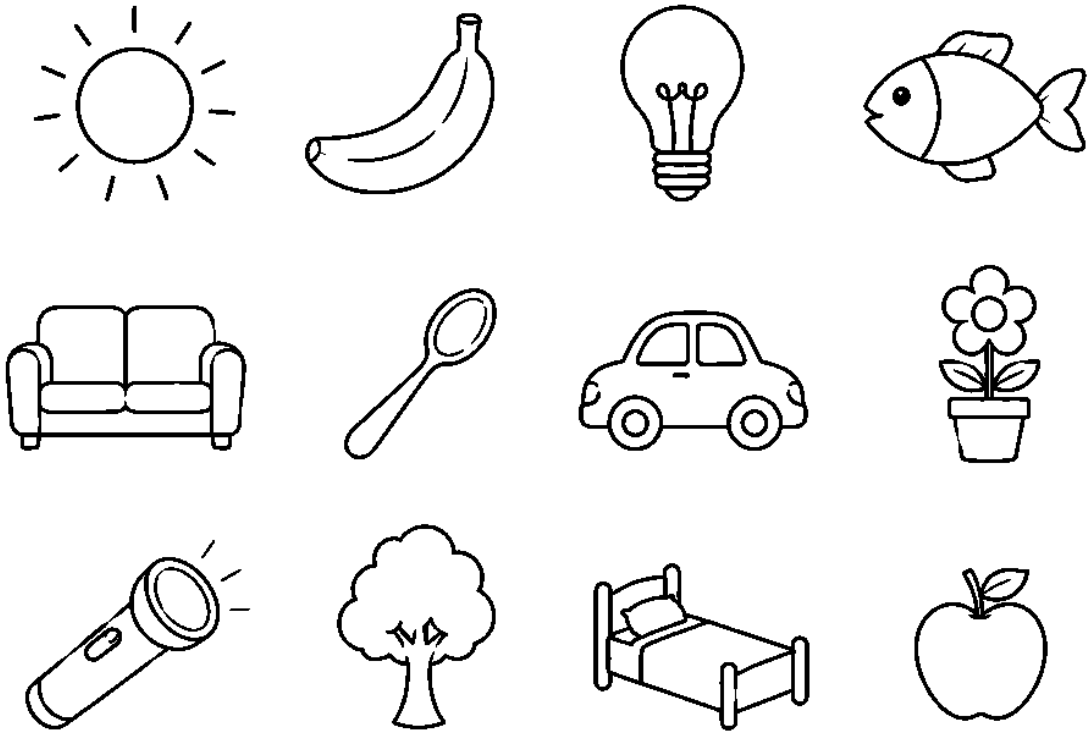

CIRCULE OS OBJETOS QUE PRODUZEM LUZ.

2. O QUE É MENOR? CIRCULE.

1

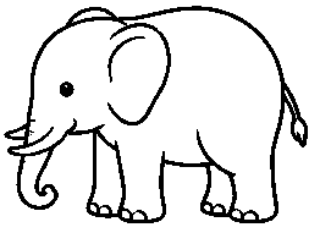

X

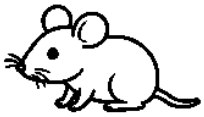

2

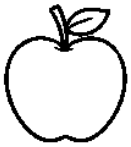

X

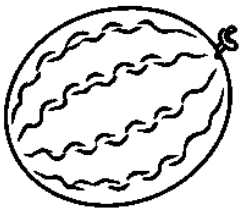

3

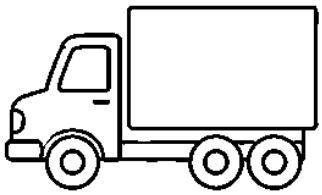

X

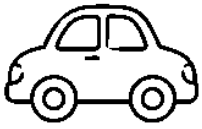